Crab Life Cycle

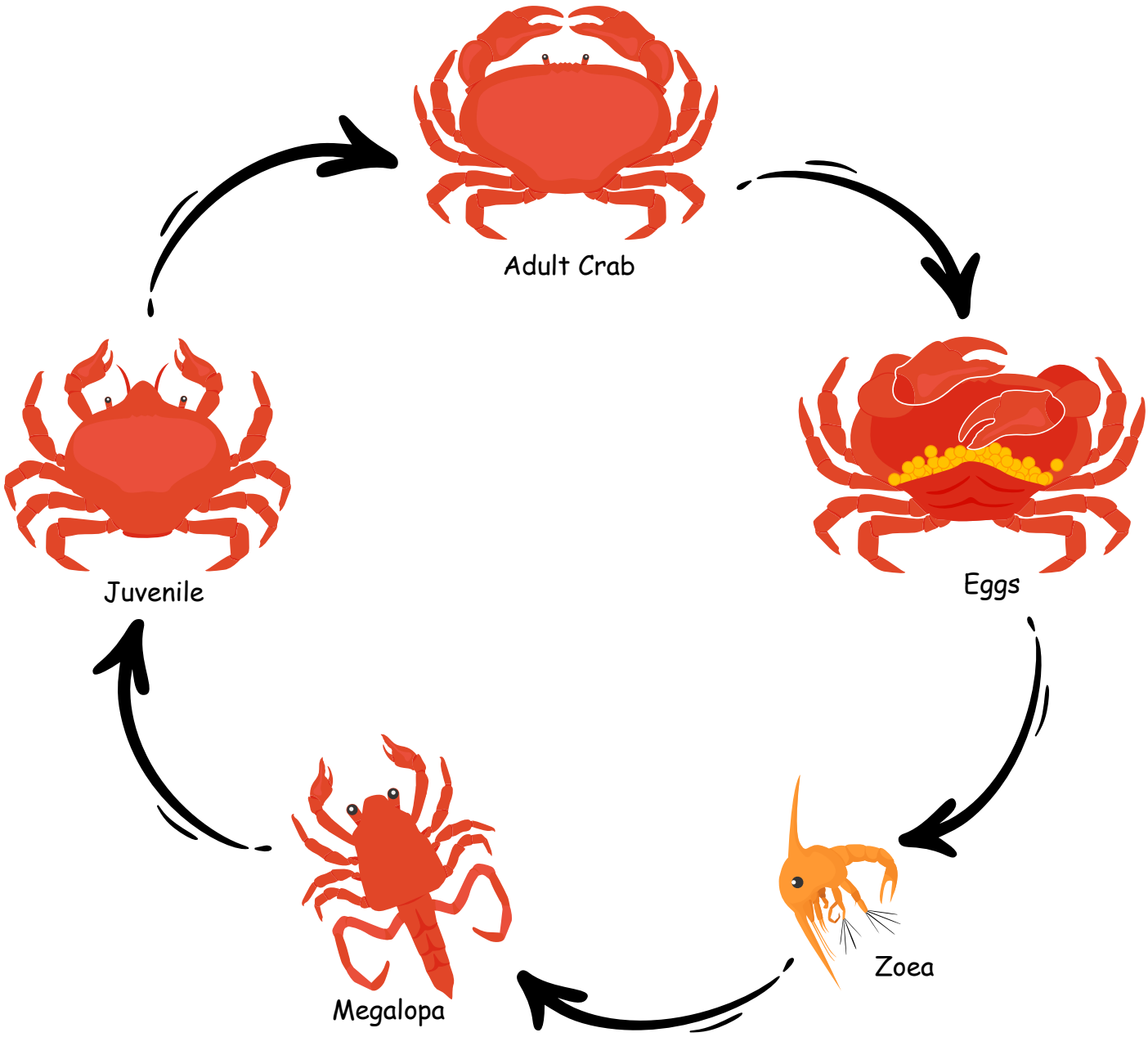

Parts of a Crab

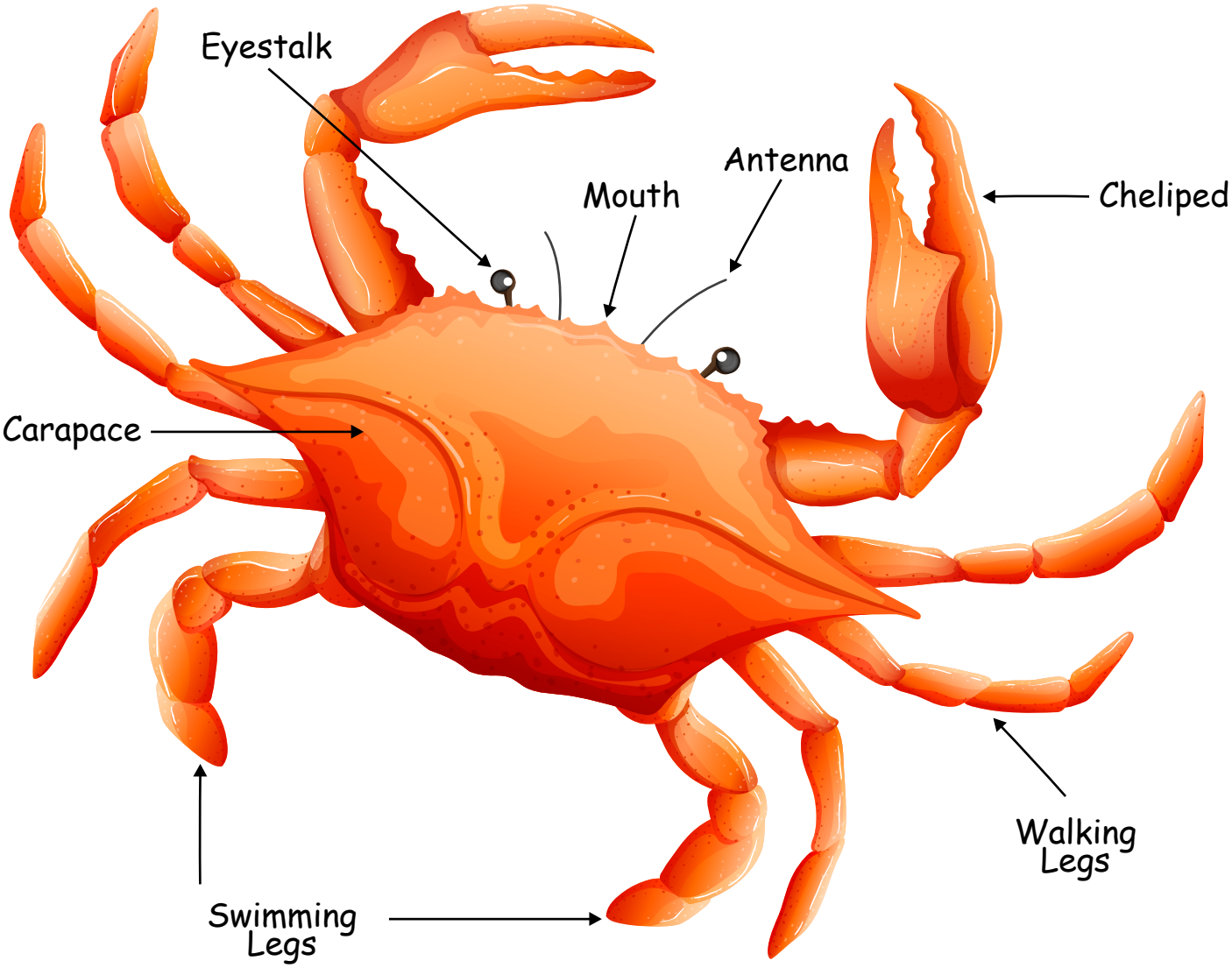

Fun Facts:

- Crabs have 10 legs.
- Crabs can swim.
- The front two legs have claws.
- The back two legs help crabs swim.
- Crabs have two eyestalks. Any eyestalk may be long.
- Crabs have hard outer shell.
- Crabs can molt or shed their shell as they grow.

Name:_____

Label a Crab

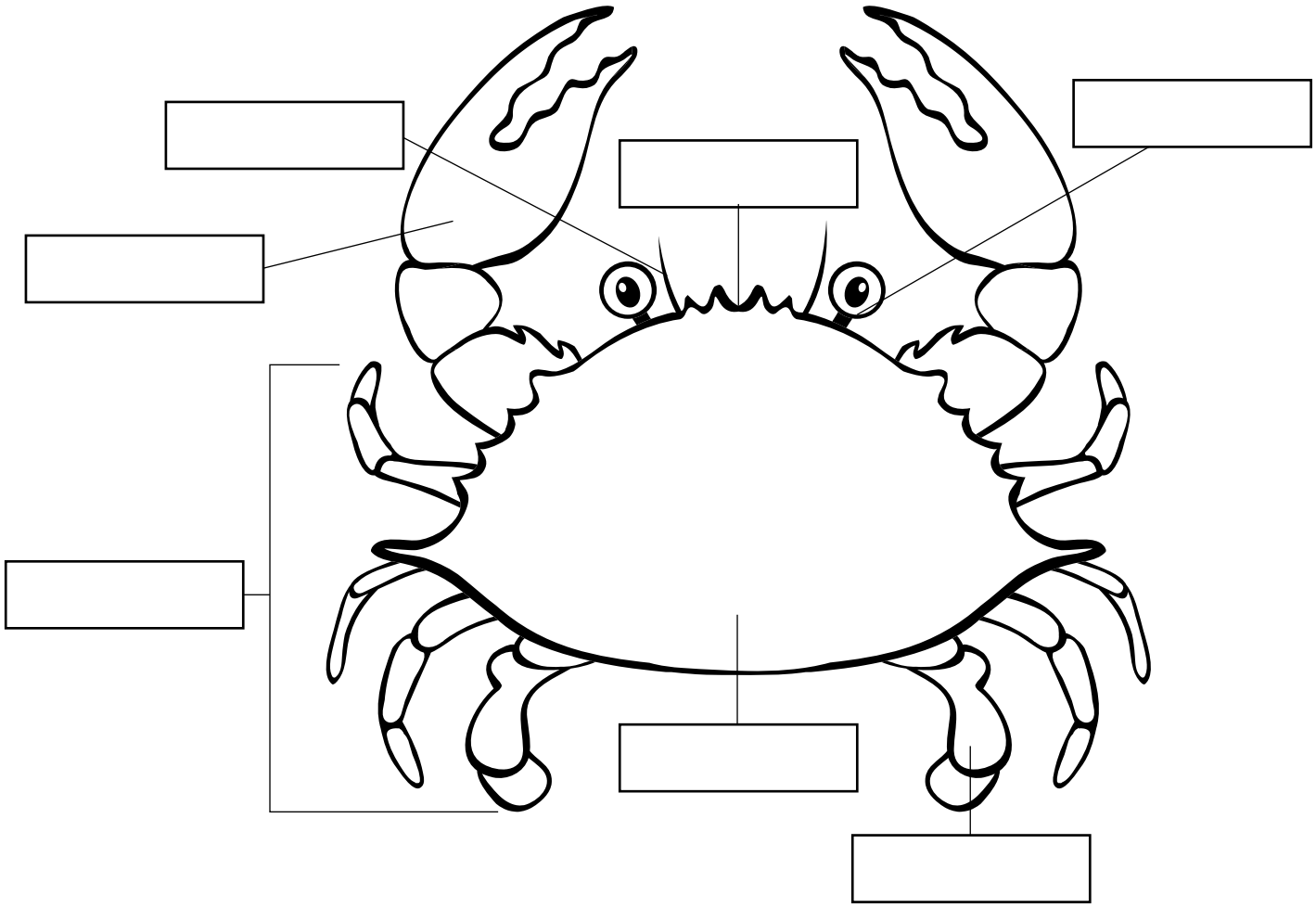

Directions: Label the parts of a common crab by using the word box below.

Walking Legs	Antenna	Eyestalk	Swimming Legs
Carapace	Mouth	Cheliped	

Name:_____

Anatomy of a Crab

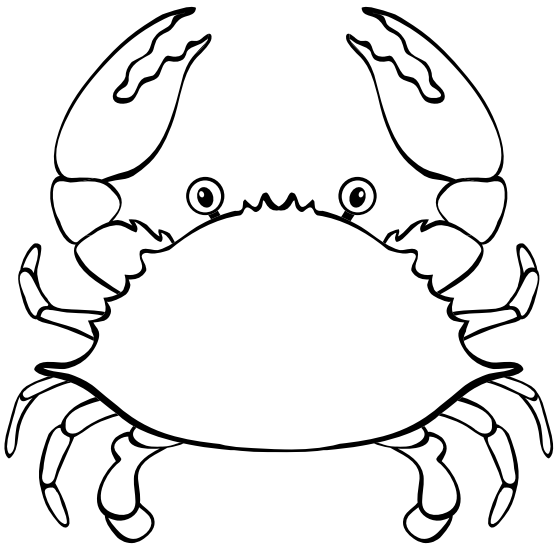

Directions: Match the following parts of the crab to their functions.

1. _____ Chelipeds
2. _____ Propodus
3. _____ Walking Legs
4. _____ Rostrum
5. _____ Eye
6. _____ Carapace
7. _____ Carpus
8. _____ Merus

A. Crustacean limb, especially in a claw-bearing limb

B. Also named claw, nipper, or pincer, is a pincer-like organ terminating certain limbs of some arthropods

C. Used to move around sideways

D. A stiff snout or anterior prolongation of the head

E. Hard upper shell

F. The group of small bones between the main part of the forelimb and the metacarpus

G. Largest section of the leg

H. Used for vision

Name:_____

All About Crabs

3-2-1 Organizer

3 Things I have learned

1. _____
2. _____
3. _____

2 Interesting Facts

1. _____
2. _____

1 Question I still have

1. _____

Name:_____

Crab Observation

Describe each stage of a crab's life cycle.

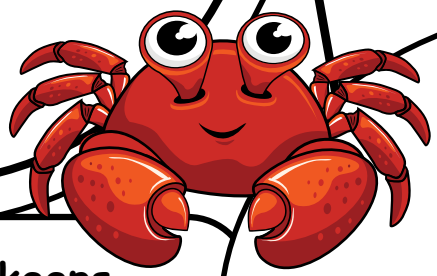

What does a crab look like?

Where do crab's live?

How does a crab keeps itself safe?

List some things that crab's eat:

Name:_____

Life of a Crab

Directions: *Cut and paste the life cycle of a crab into the correct order. Then write a few sentences about it.*

First,	paste here	Next,	paste here
Then,	paste here	Last,	paste here

First, _____

Next, _____

Then, _____

Last, _____

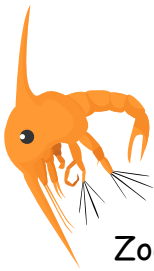

Zoea

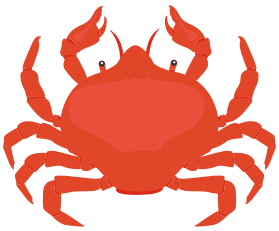

Juvenile

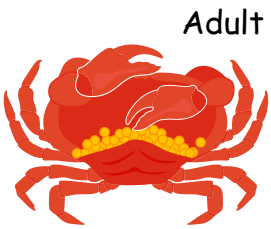

Eggs

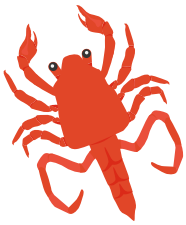

Megalopa

Name:_____

Crabs

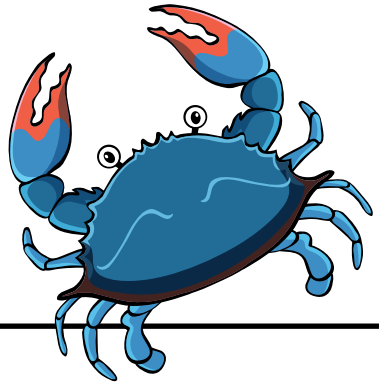

can _____

_____

_____

_____

have _____

_____

_____

_____

are _____

_____

_____

_____