Dinosaur Counting

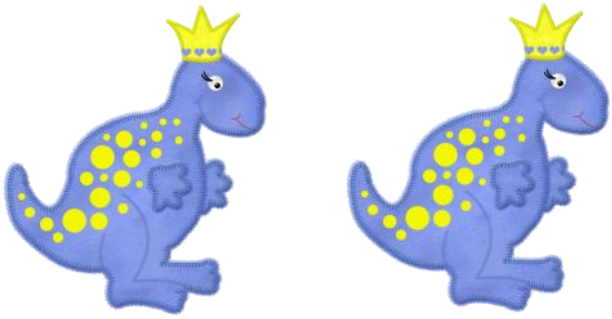

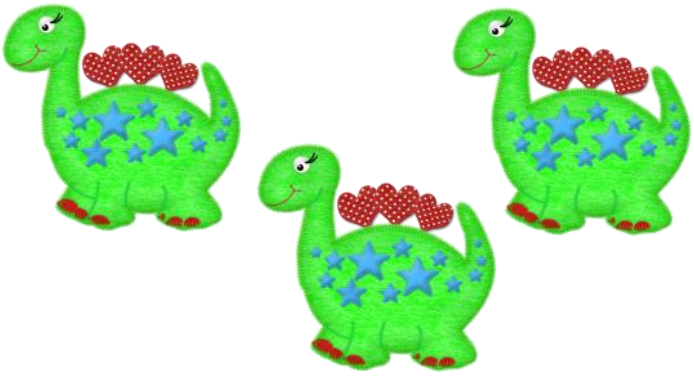

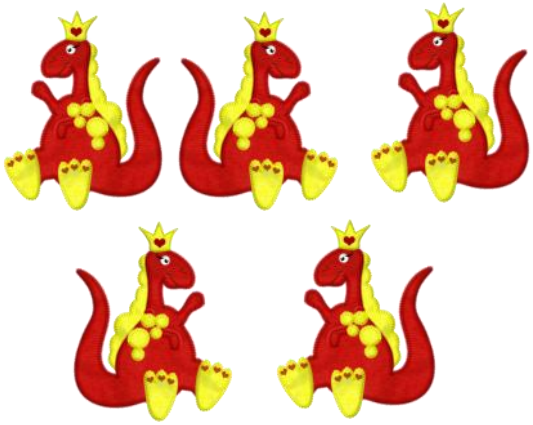

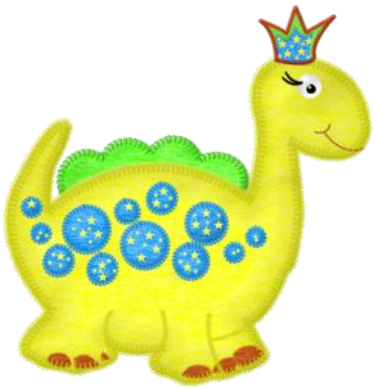

Look at the picture and count how many in each square.

Write the answers in the blanks.

Created By: www.3boysandadog.com/deals